A Vision of Victory
WWW.VVACADEMY.COM
VV ACADEMY
LGO EXAM -POSTMAN EXAM -MTS EXAM MATERIAL

GDS TO PM/MTS ANDHRA PRADESH CIRCLE-2023

(1.) A Railway Station, where the beats of two transit sections join and where the mails brought by one of them are handed over to the other, is called as
(A.) Changing Station (B.) Connecting Station
(C.) Changing Section (D.) Connecting Section

(2.) Where should be the Postage Stamp affixed of the address side of the envelope?
(A.) Left hand top corner (B.) Right hand below corner
(C.) Right hand top corner (D.) Left hand below corner

(3.) The address should be written in Roman letters and in Arabic figures, if the articles addressed to
(A.) Foreign Countries (B.) Government Offices
(C.) Local (D.) None of the above

(4.) Which of the following articles addressed to the particular person or firm in whose name the Post Box stands registered will be delivered/paid through the Postman?
(A.) Registered Articles (B.) Insured Articles
(C.) VP Articles (D.) All of the above

(5.) Within how many days Renter of Post Box should inform the Postmaster about change of his address?
(A.) 15 days (B.) 7 days (C.) 10 days (D.) 5 days

(6.) Any person who desires to avail Post Box facility should submit an application in prescribed form to……
(A.) Concerned Postmaster (B.) Divisional Head
(C.) Sub Divisional Head (D.) Mail Overseer

(7.) The following persons are entitled to use Service Postage Stamps on official postal articles sent by them provided the articles posted relate to Govt. Service.
(A.) Retired Govt. Official (B.) Govt. Officials on Leave
(C.) Private Bodies (D.) All Govt. Officials

(8.) Which of the following imported postal articles will not be transmitted by Post unless and until the Customs Duty payable has been paid?
(A.) Coins & Bullions (B.) Jewellery
(C.) Precious Stones (D.) All of the above

(9.) Which of the following is the Head Quarter of Rajasthan Circle?
(A.) Jodhpur (B.) Udaypur (C.) Jaipur (D.) Ajmer

(10.) The working hours of the Post Offices are generally fixed by
(A.) Divisional Head (B.) Sub Divisional Head
(C.) Head of the Circle (D.) Head of the Region

(11.) Registered Newspapers and Packets of Regd. Newspapers are accepted on Sundays and PH Holidays without payment of any Late Fee at following offices...
(A.) Press Sorting Offices (B.) RMS Offices
(C.) Night Post Offices (D.) All of the above

(12.) Following franked articles will be treated as unpaid.
(A.) Bearing previous date (B.) Bearing latter date

A Vision of Victory
WWW.VVACADEMY.COM
VV ACADEMY
LGO EXAM -POSTMAN EXAM -MTS EXAM MATERIAL

(C.) Posted in letter box (D.) All above

(13.) Who is authorized to issue valid license for the use of Franking Machine on hire from Department of Posts by the Govt. Offices?
(A.) Postmaster General (B.) Director Postal Services
(C.) Divisional Head (D.) Inspector Posts

(14.) The general maximum weight for International Speed Post (EMS) is….
(A.) 35 kg (B.) 50 kg (C.) 25 kg (D.) 05 kg

(15.) How much additional discount is offered in case of monthly revenue is more than Rs. 25lakhs for Corporate Customers under BNPL, Speed Post?
(A.) 3% (B.) 4% (C.) 5% (D.) 2%

(16.) The minimum tariff for Business Parcel articles begins with the weight of……..
(A.) 2 kg (B.) 500 gm (C.) 1kg (D.) 5 kg

(17.) When was Domestic Philatelic Deposit Account System was introduced at all Philatelic Bureau I India?
(A.) 15/08/1947 (B.) 26/01/1950 (C.) 01/08/1965 (D.) 01/02/1995

(18.) How many stamps contains in single My Stamp Sheet?
(A.) 8 (B.) 10 (C.) 18 (D.) 12

(19.) How many years deposits can be made from the date of opening of Sukanya Samruddhi Account?
(A.) 15 Years (B.) 18 Years (C.) 21 Years (D.) 05 Years

(20.) What is the amount of minimum deposit under Senior Citizen Saving Scheme (SCSS)?
(A.) Rs. 1, 00,000 (B.) Rs. 1,000
(C.) Rs. 10,000 (D.) Rs. 10, 00,000

(21.) What is the maximum age limit to join saving banks account holders under Pradhan Mantri Jeevan Jyoti Beema Yojana (PMJJBY)?
(A.) 50 Years (B.) 60 Years (C.) 65 Years (D.) 45 Years

(22.) Who is the Nodal Agency for implementation and monitoring of New Pension System (NPS)?
(A.) Department of Posts (B.) PFRDA
(C.) NIC (D.) SEBI

(23.) What is the maximum term available for Gram Priya Policy?
(A.) 15 Years (B.) 05 Years (C.) 10 Years (D.) 20 Years

(24.) After how many years Loan facility is available under PLI Whole Life Assurance (Suraksha)?
(A.) 3 Years (B.) 2 Years (C.) 5 Years (D.) 4 Years

(25.) The bags which are forwarded onwards unopened are termed as……..
(A.) Transit Bags (B.) Due Bags
(C.) Forward Bags (D.) Loose Bags

(26.) A journey performed by a set of section travelling on duty from one end of its beat to the other is called as…….
(A.) Set (B.) Trip (C.) Section (D.) Beat

(27.) Bags returned empty to UBO/ DBO/ CBO / PO or sacks containing such bags are treated as
(A.) Transit Bags (B.) Account Bags

A Vision of Victory
WWW.VVACADEMY.COM
VV ACADEMY
LGO EXAM -POSTMAN EXAM -MTS EXAM MATERIAL

(C.) Packet Bags (D.) Mail Bags

(28.) Which order is issued by a Superintendent of RMS prescribing changes in Sorting Lists?
(A.) D Order (B.) B Order (C.) A Order (D.) C Order

(29.) Following bags are not treated as due bags.
(A.) Cash Bags (B.) Transit Bags
(C.) Account Bags (D.) Branch Office Bags

(30.) Trial Cards are known as
(A.) M 56(a) (B.) M 36(a) (C.) M 26(a) (D.) M 46(a)

(31.) Who was the first woman to present the Union Budget in the Lok Sabha?
(A.) Nirmala Sitharaman (B.) Meira Kumar
(C.) Sarojini Naidu (D.) Indira Gandhi

(32.) The term 'Googly is associated with which game?
(A.) Hockey (B.) Football (C.) Badminton (D.) Cricket

(33.) Who was awarded first Dadasaheb Phalake Award for Life Time contribution to Indian Cinema?
(A.) Meena Kumari (B.) Nargis
(C.) Devika Rani (D.) Geeta Bali

(34.) From where did Mahatma Gandhi begin his historic Dandi March?
(A.) Champaran (B.) Dandi
(C.) Chauri chaura (D.) Sabarmati Ashram

(35.) Who wrote Panchatantra' to teach political science to his royal disciples?
(A.) Vishnu Sharma (B.) Chetan Bhagat
(C.) Khushwant Singh (D.) Vinod Dua

(36.) The smallest bone in human body is located in
(A.) Eye (B.) Ear
(C.) Nose (D.) None of above

(37.) Which Asian country is hosting G20 Summit during the year 2023?
(A.) Nepal (B.) India (C.) Sri Lanka (D.) Indonesia

(38.) Which one of the following states is in the western part of India?
(A.) Bihar (B.) Telangana
(C.) Arunachal Pradesh (D.) Gujarat

(39.) …….is a Wild Life Sanctuary located in the State of Assam?
(A.) Manas National Park (B.) Anshi National Park
(C.) Alapakkam National Park (D.) None of above

(40.) Which one of the following States was formed in June, 2014 In India?
(A.) Assam) (B.) Nagaland (C.) Telangana (D.) Jharkhand

(41.) 3/5+8/11=?
(A.) 11/55 (B.) 25/55 (C.) 55/73 (D.) 73/55

(42.) The largest 5 digit number divisible by 6 is?
(A.) 99992 (B.) 99994 (C.) 99998 (D.) 99996

A Vision of Victory
WWW.VVACADEMY.COM
VV ACADEMY
LGO EXAM -POSTMAN EXAM -MTS EXAM MATERIAL

(43.) The price of a book was Rs. 225. Due to inflation, the price was increased by 5%. What was the new price of the book?
(A.) 235.25 (B.) 236.25
(C.) 237.25 (D.) None of these

(44.) India sold an article for Rs. 1308 and got 9% profit. What was its cost price?
(A.) Rs. 1150 (B.) Rs. 1200 (C.) Rs. 1100 (D.) Rs. 800

(45.) If 30 men can do a piece of work in 18 days, in how many days will 36 men complete it?
(A.) 9 days (B.) 12 days (C.) 15 days (D.) 18 days

(46.) A Finance Company sold shares worth Rs. 9540. If each share cost Rs. 45, find the total number of shares sold?
(A.) 265 (B.) 212 (C.) 200 (D.) 220

(47.) A car travels for 6 hours and covers a distance at the speed of 60kms per hour. If it travels at the speed 80 kms per hour, how much time it would take to cover the same distance?
(A.) 4 1/2 (B.) 4 3/4 (C.) 4 1/4 (D.) 8 hours

(48.) Pradnya invested Rs. 50,000 for 2 years by simple Interest. She got Rs. 60,000 after 2 years, then calculate the rate of interest p.a.?
(A.) 12% (B.) 20% (C.) 0.1% (D.) 10%

(49.) Average of 12 numbers is 20.If we add 20 to the group of these numbers. What will be the average?
(A.) 13 (B.) 21 (C.) 20 (D.) 13.5

(50.) A train travels 432 km distance in 6 hours. What distance does it travel in 9 hours?
(A.) 648 km (B.) 576 km (C.) 768 km (D.) 864 km

GDS TO PM/MTS ANDHRA PRADESH CIRCLE-2023 KEY

ANSWER

(1.)	A	**(2.)**	C	**(3.)**	A	**(4.)**	D	**(5.)**	B
(6.)	A	**(7.)**	D	**(8.)**	D	**(9.)**	C	**(10.)**	C
(11.)	D	**(12.)**	D	**(13.)**	A	**(14.)**	A	**(15.)**	D
(16.)	A	**(17.)**	C	**(18.)**	D	**(19.)**	A	**(20.)**	B
(21.)	A	**(22.)**	B	**(23.)**	C	**(24.)**	D	**(25.)**	C
(26.)	B	**(27.)**	C	**(28.)**	C	**(29.)**	A	**(30.)**	C
(31.)	D	**(32.)**	D	**(33.)**	C	**(34.)**	D	**(35.)**	A
(36.)	B	**(37.)**	B	**(38.)**	D	**(39.)**	A	**(40.)**	C
(41.)	D	**(42.)**	D	**(43.)**	B	**(44.)**	B	**(45.)**	C
(46.)	B	**(47.)**	A	**(48.)**	D	**(49.)**	C	**(50.)**	A