A Vision of Victory
WWW.VVACADEMY.COM
VV ACADEMY
LGO EXAM -POSTMAN EXAM -MTS EXAM MATERIAL

GDS TO PM/MTS NORTH EAST CIRCLE-2021

(1.) If the payee of a Money order cannot be found, or if the payee refuses to take payment of the Money order, the amount of the Money order will be
(A.) kept at the post office
(B.) Returned to the remitter free of charge
(C.) Both (A) and (B)
(D.) None of the above

(2.) Philately is
(A.) The hobby of collection and study of postage stamps
(B.) The selling of Postcards
(C.) The booking of letters
(D.) The study of Physics

(3.) Who is currently eligible for taking a Postal Life Insurance Policy?
(A.) A government official (B.) Employees of theCorporate sector
(C.) Judges and Lawyers (D.) All of the above.

(4.) When does a PLI Policy becomes payable with the bonus accrued on it?
(A.) When the insurant attains the age specified in the Policy
(B.) On the death of the insurant
(C.) Both (A.) and (B.)
(D.) None of the above

(5.) Which of the following come under Prohibited Articles?
(A.) Any indecent or obscene printing, painting or photograph
(B.) Anything contradicting any enactment for the time being in force
(C.) Any dangerous, explosive substances
(D.) All of the above.

(6.) A speed Post article in India can have a maximum weight of
(A.) 10 kg (B.) 35 Kg (C.) 50 kg (D.) 60 Kg

(7.) KYC Documents are necessary for the opening of
(A.) Savings Account (B.) RD Account
(C.) TD Account (D.) All of the above

(8.) What should be the maximum weight of a letter?
(A.) 2 kg (B.) 1 Kg (C.) 3 kg (D.) 500 Gm

(9.) Under which of the following categories the sale of Gangajal comes?
(A.) Media Post (B.) Business Post
(C.) Registered Post (D.) None of the above

(10.) Which stamps are used to commemorate important events?
(A.) Revenue Stamps (B.) Commemorative Stamps
(C.) Service Stamps (D.) My Stamps

(11.) Which of the following are under the account jurisdiction of a Head Post Office?

A Vision of Victory WWW.VVACADEMY.COM
VV ACADEMY
LGO EXAM -POSTMAN EXAM -MTS EXAM MATERIAL

(A.) Sub Post Office (B.) Branch Post Office
(C.) Division Office (D.) Both (A.) and (B.)

(12.) The officer in charge of a Sub Post Office is known as
(A.) Sub Postmaster (B.) Senior Postmaster
(C.) Senior Postman (D.) Inspector Posts

(13.) Which of the following are contained in a peed Post Bag?
(A.) Speed Post articles (B.) Speed Post Money orders
(C.) Speed Post List (D.) All the above

(14.) The Face of an article is
(A.) The side on which the address is written
(B.) The reverse side of the side where address is written
(C.) Both (A) and (B)
(D.) None of the above

(15.) Which of the following is correct about late letters?
(A.) Late letters are presented at the window of a Post office
(B.) Late letters can be posted after the closing hour prescribed but within the interval allowed for posting of such letters with the prescribed late fee in addition to postage.
(C.) Both (A) and (B)
(D.) None of the above

(16.) What does DMSL stand for?
(A.) Due Mail and Sorting List (B.) Demi Mail Section List
(C.) Delayed Mail Section List (D.) Despatch Mail Serial List

(17.) NSH can close bag to which of the following offices?
(A.) Sub Post offices attached to the NSH
(B.) Branch Post offices
(C.) Divisional office
(D.) Circle office

(18.) NSH deals with which kind of articles?
(A.) Registered newspaper (B.) Speed Post articles
(C.) Ordinary articles (D.) Registered articles

(19.) TD stands for what in the context of mail offices
(A.) Tall Delivery (B.) Town Delivery
(C.) Text Despatch (D.) None of the above

(20.) Which type of article is a vernacular article on which the incorrect destination has been written in English by the office of posting?
(A.) Mis-sent article (B.) Trial cards
(C.) Mis-directed article (D.) None of the above

(21.) Which of the following is true of So Slip?
(A.) SO Slip received by SO should be signed and date stamped

A Vision of Victory
WWW.VVACADEMY.COM
VV ACADEMY
LGO EXAM -POSTMAN EXAM -MTS EXAM MATERIAL

(B.) HO Slip is sent by HO to its SOS
(C.) SO Slip contains details of accountable articles
(D.) All of the above

(22.) A village postman should now the following:
(A.) Rate of inland postage
(B.) Charges for insurance and commission on Money Orders
(C.) Be able to fill up forms like Money Order, SB etc
(D.) All of the above

(23.) Undelivered articles and unpaid Money Order should be
(A.) Handed over by postman with receipts and acknowledgements to Post office.
(B.) Kept in the postman's own custody
(C.) Kept inside the Postman's bag
(D.) None of the above

(24.) In case of payment of Money order to a minor, which of the following is true?
(A.) . When a minor is staying with his parents, payment can be made to the parent on his signing the MO on behalf of the minor
(B.) Where the minor is old enough to understand the nature of the transaction, payment should be made to the minor himself
(C.) Both (A) and (B)
(D.) None of the above

(25.) Postman's Book of Receipt must contain
(A.) Intimation relating to insured article
(B.) Intimation relating to parcels weighing more than 10 kg
(C.) Intimation relating to VP articles exceeding Rs.100 in value
(D.) All of the above

(26.) Which of the following is true of the date shown by the date stamps and seals of a set of section or mail office?
(A.) it should be that of the day when the working hours of the set end
(B.) It should be that of the day when the working hours of the set begin
(C.) It should be that of the next day
(D.) None of the above

(27.) Who can be asked to enter the Railway platform at any time for exchange of mails?
(A.) Mail Guard (B.) Sorting Assistants
(C.) MTS (D.) All of the above

(28.) Transit bags must always be closed and sealed in the presence and under the direct supervision of
(A.) Head Sorting Assistant (B.) MTS
(C.) Sorting Assistant (D.) None of the above

(29.) The Due Mail List of a section shows the following
(A.) The names of the stations and/or Mails Offices

A Vision of Victory
WWW.VVACADEMY.COM
VV ACADEMY
LGO EXAM -POSTMAN EXAM -MTS EXAM MATERIAL

(B.) The hours at which mails are received and dispatched
(C.) Details of the mails and in what cases they will be enclosed in transit bags
(D.) All of the above

(30.) Who submits the Daily Report of the Set to the Superintendent?
(A.) The Mail Guard
(B.) The Head Sorting Assistant
(C.) The Van attendant
(D.) The Sorting Assistant

(31.) Who is responsible for controlling the working of Post offices under the jurisdiction of a Postal Division?
(A.) Senior Superintendents or Superintendents of post Offices
(B.) Assistant Superintendents Post Offices
(C.) Senior Postmaster
(D.) Sub Divisional inspector

(32.) Which of these is not type of a Post Office?
(A.) Head Post Office
(B.) Sub Post Office
(C.) ED Branch Post Office
(D.) Area Post Office

(33.) Gujrat Circle has the following jurisdiction
(A.) Gujrat State only
(B.) Gujrat State and Daman
(C.) Gujrat State and Daman and Diu
(D.) Gujrat State and Diu

(34.) How are Night Post Offices different from other Post Offices?
(A.) They function on Sundays and National, holidays
(B.) They function only at night
(C.) They do not book articles
(D.) None of the above

(35.) Which of the following is not issued by Post Offices?
(A.) Postcard
(B.) Coin
(C.) Stamps
(D.) Inland Letter Card

(36.) What is the main function of a Philatelic Bureau?
(A.) To practice philosophy
(B.) To promote peace and harmony
(C.) To look after the needs of philatelists and stamp collectors
(D.) To book Registered Newspapers

(37.) For the use of a Franking machine, what is necessary?
(A.) A valid license issued by the Head of the Division
(B.) Knowledge of mechanics
(C.) An overseas address proof
(D.) None of the above

(38.) When wax cloth is used for the protection of a parcel, packet or letter, it should
(A.) Be used as an inside cover
(B.) Be used as an outside cover
(C.) Be used both inside and outside
(D.) None of the above

(39.) Coin, Bullion, currency or bank notes should be sent by

A Vision of Victory WWW.VVACADEMY.COM
VV ACADEMY
LGO EXAM -POSTMAN EXAM -MTS EXAM MATERIAL

(A.) Unregistered Post (B.) Insured Post
(C.) Unregistered Parcel (D.) None of the above

(40.) What should not be posted in letter boxes?
(A.) Letters (B.) Postcards
(C.) Stamps (D.) Machine franked articles

(41.) When posting a letter on which stamps are affixed as pre payment charges, what is generally advised to the public?
(A.) To use minimum number of stamps of appropriate higher denominations
(B.) To use maximum number of stamps
(C.) To not use any stamps
(D.) None of the above

(42.) Registered articles can only be delivered to
(A.) The addressee himself or herself
(B.) The agent of the addressee authorized in writing by the addressee
(C.) Both (A.) and (B.) above
(D.) None of the above

(43.) Parcels above 10 kg, which are to be delivered only at the post office window should be claimed by the addressee within
(A.) 7 Days (B.) 8 Days (C.) 10 Days (D.) 30 Days

(44.) The payment of a Money Order is generally made
(A.) At the address of the payee (B.) At the post office window
(C.) At the address of the sender (D.) None of the above

(45.) Which of the following is false?
(A.) Only fully pre paid unregistered articles of the letter mail are delivered through Post Box
(B.) The Renter of the Post Box should submit an application in writing to the authority Concerned
(C.) The Renter can demand any particular Post Box number
(D.) None of the above

(46.) A postal article can be redirected free of charge, if
(A.) The article cannot be delivered owing to the addressee being elsewhere
(B.) The article is received damaged at the delivery Post office
(C.) The article has once been tendered to the addressee by the post office
(D.) All of the above

(47.) Which of the following statements are true with respect to instructions regarding change of residence?
(A.) Persons changing their address should inform in writing both at the place which they are leaving and at the place to which they are going regarding the disposal of postal articles.
(B.) The instructions must be simple and direct
(C.) Both (A) and (8)
(D.) None of the above

(48.) Articles addressed to deceased persons are ordinarily dealt as

A Vision of Victory
WWW.VVACADEMY.COM
VV ACADEMY
LGO EXAM -POSTMAN EXAM -MTS EXAM MATERIAL

(A.) Speed Post article (B.) Unclaimed article
(C.) Damaged article (D.) All of the above

(49.) In cases where the transmission or delivery of letters would be delayed by the dispatch or delivery at the same time of books pattern or sample packets or parcels, such articles may be held back in the office of posting for a period not exceeding
(A.) 1 Day (B.) 2 Days (C.) 3 Days (D.) 1 Week

(50.) Who is entitled to use Service Stamps?
(A.) All Government officials for official duties
(B.) Government officials on leave
(C.) Retired Government officials
(D.) All public

(51.) Sattriya dance is a classical dance form of which state?
(A.) Meghalaya (B.) Gujrat (C.) Orissa (D.) Assam

(52.) When did Quit India Movement take place?
(A.) 1942 (B.) 1941 (C.) 1947 (D.) 1945

(53.) Bhaichung Bhutia is renowned for which of the following sports?
(A.) Tennis (B.) Swimming
(C.) Football (D.) None of the above

(54.) Tawang district is part of which Indian state?
(A.) Mizoram (B.) Arunachal Pradesh
(C.) Orissa (D.) Assam

(55.) "Loktak Lake" is in which of the following states?
(A.) Meghalaya (B.) Manipur (C.) Tanjapur (D.) None

(56.) Popularly known as the father of the Nation?
(A.) Mahatma Gandhi (B.) Jawaharlal Nehru
(C.) Rabindranath Tagore (D.) Sardar Patel

(57.) Which river is also called as Dakshin Ganga?
(A.) Brahmaputra (B.) Godavari (C.) Yamuna (D.) Padma

(58.) Right to freedom of speech is a
(A.) Fundamental Right. (B.) Fundamental Duty
(C.) Directive Principle (D.) None of the above

(59.) Bangladesh was carved out of which Indian state after partition?
(A.) Uttar Pradesh (B.) Gujrat
(C.) Punjab (D.) Bengal

(60.) Who was the Chairman of the Drafting Committee for the Constitution of India?
(A.) Mahatma Gandhi (B.) Dr BRAmbedkar
(C.) Jawaharlal Nehru (D.) Subhash Chandra Bose

(61.) Average of Rs 2000, Rs 3000 and Rs 4000 is
(A.) 1000 (B.) 2000 (C.) 3000 (D.) 4000

A Vision of Victory
WWW.VVACADEMY.COM
VV ACADEMY
LGO EXAM -POSTMAN EXAM -MTS EXAM MATERIAL

(62.) Average of three numbers is 25. For this to be true, what can be the possible set of these three numbers?
(A.) 25,25,25 (B.) 20,25,30
(C.) 24,25,26 (D.) All the above

(63.) If a person earns Rs 2000 after one year from his deposit of Rs 1000 in a bank, then what will be the simple interest imposed by the bank
(A.) 100% (B.) 10%
(C.) 200% (D.) None of the above

(64.) A train of length 500m crosses a pole in 10seconds, and then the speed of the train is equal to
(A.) 50 m/s (B.) 40 m/s
(C.) 30 m/s (D.) None of the above

(65.) (7x4+3-2x5) is equal to
(A.) 21 (B.) 20 (C.) 56 (D.) 43

(66.) 20 % of 240is equal to
(A.) 46 (B.) 48 (C.) 50 (D.) 24

(67.) When 30% of 240is added to 10, the number is equal to
(A.) 80 (B.) 82 (C.) 84 (D.) 86

(68.) The cost of article is Rs 100. For a gain of Rs.20, what should be the sale price of this article?
(A.) 80 (B.) 90
(C.) 95 (D.) None of the above

(69.) If Simple interest of 10% per annum is imposed on Rs 1000 deposit, then the total deposit will be equal to what amount after one year?
(A.) 1000 (B.) 1100 (C.) 1200 (D.) 1300

(70.) If Simple interest of 5% per annum is imposed on Rs 1000 deposit, then the total deposit will be equal to what amount after two years?
(A.) 1000 (B.) 1100 (C.) 1200 (D.) 1300

(71.)

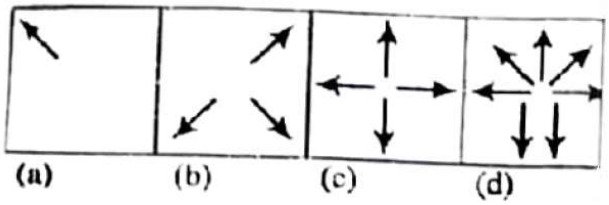

Group of 4 figures are shown out of which one is the odd one out. Find that one.

(A.) a (B.) b (C.) c (D.) d

(72.)

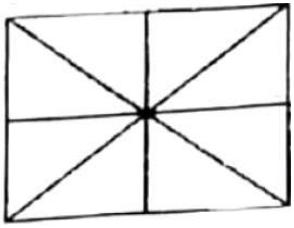

How many straight lines are there in the figure given below?

A Vision of Victory
WWW.VVACADEMY.COM
VV ACADEMY
LGO EXAM -POSTMAN EXAM -MTS EXAM MATERIAL

(A.) 4 (B.) 6 (C.) 7 (D.) 8

(73.) Mirror image of 12698 is

(a) 12698 (b) 8ɐƐ1
(c) 12968 (d) 1Ƽ698

(A.) a (B.) b (C.) c (D.) d

(74.)

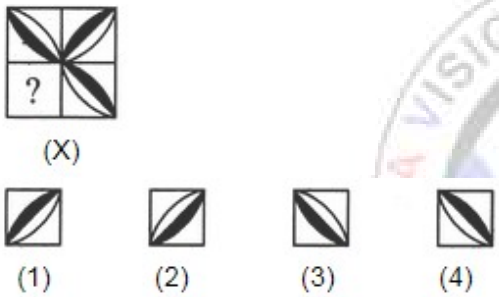

Which answer figure will complete the pattern in the question figure?

(A.) 1 (B.) 2 (C.) 3 (D.) 4

(75.)

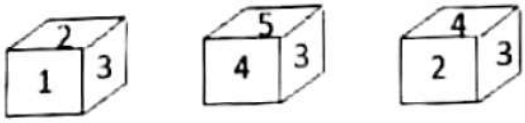

Three positions of a dice are shown below. What number will come opposite to the face containing '3'?

(A.) 1 (B.) 5
(C.) 2 (D.) None of the above

A Vision of Victory
WWW.VVACADEMY.COM
VV ACADEMY
LGO EXAM -POSTMAN EXAM -MTS EXAM MATERIAL

GDS TO PM/MTS NORTH EAST CIRCLE-2021 KEY

ANSWER

(1.)	B	**(2.)**	A	**(3.)**	D	**(4.)**	C	**(5.)**	D
(6.)	B	**(7.)**	D	**(8.)**	A	**(9.)**	B	**(10.)**	B
(11.)	D	**(12.)**	A	**(13.)**	D	**(14.)**	A	**(15.)**	C
(16.)	A	**(17.)**	A	**(18.)**	B	**(19.)**	B	**(20.)**	C
(21.)	D	**(22.)**	D	**(23.)**	A	**(24.)**	C	**(25.)**	D
(26.)	B	**(27.)**	D	**(28.)**	A	**(29.)**	D	**(30.)**	B
(31.)	A	**(32.)**	D	**(33.)**	C	**(34.)**	A	**(35.)**	B
(36.)	C	**(37.)**	A	**(38.)**	A	**(39.)**	B	**(40.)**	D
(41.)	A	**(42.)**	C	**(43.)**	A	**(44.)**	A	**(45.)**	C
(46.)	A	**(47.)**	C	**(48.)**	B	**(49.)**	A	**(50.)**	A
(51.)	D	**(52.)**	A	**(53.)**	C	**(54.)**	B	**(55.)**	B
(56.)	A	**(57.)**	B	**(58.)**	A	**(59.)**	D	**(60.)**	B
(61.)	C	**(62.)**	D	**(63.)**	A	**(64.)**	A	**(65.)**	A
(66.)	B	**(67.)**	B	**(68.)**	D	**(69.)**	B	**(70.)**	B
(71.)	C	**(72.)**	D	**(73.)**	B	**(74.)**	B	**(75.)**	D